Fiche ……	**Connaissances géométriques** Calculs d'aires avec carreaux	

Entraînement 1 Reproduis les figures sur le quadrillage de droite

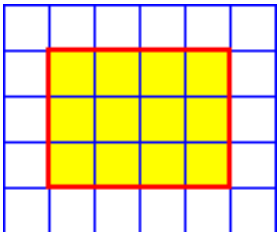

Rectangle

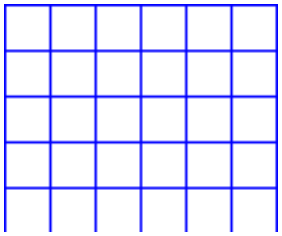

Nombre de carreaux = 12

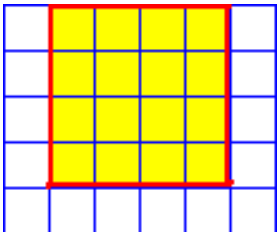

Carré

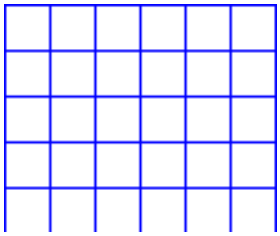

Nombre de carreaux =

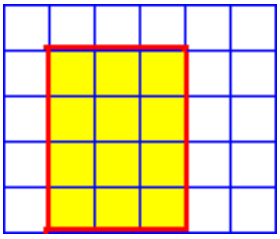

……

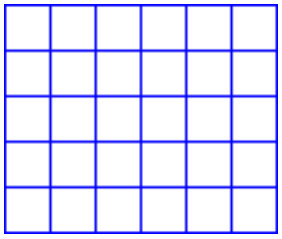

Nombre de carreaux =

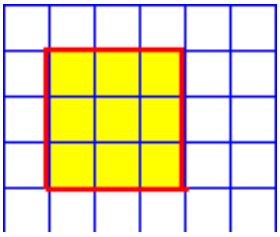

……

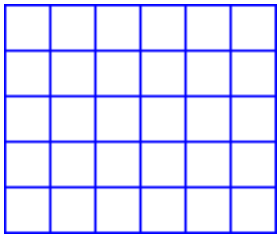

Nombre de carreaux =

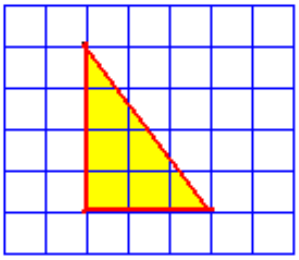

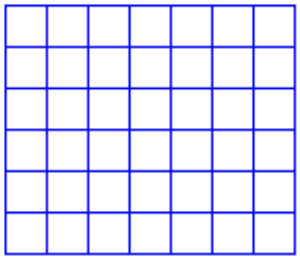

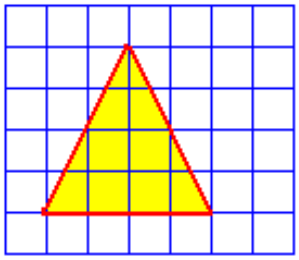

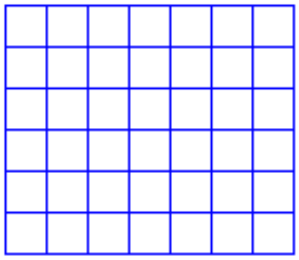

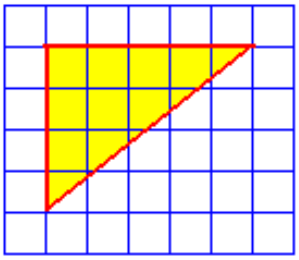

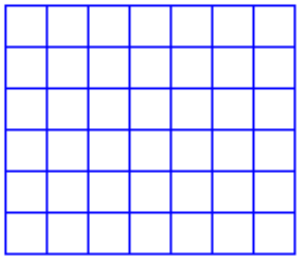

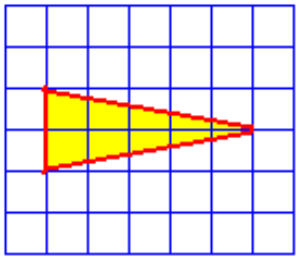

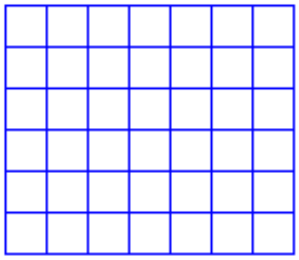

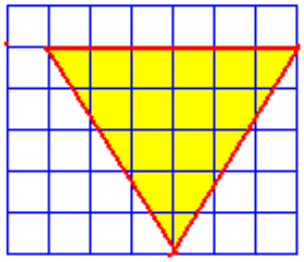

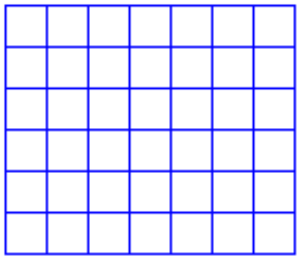

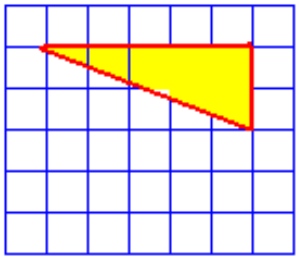

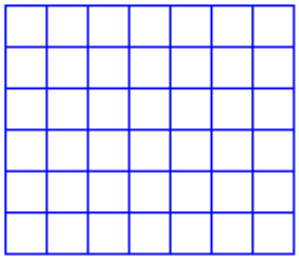

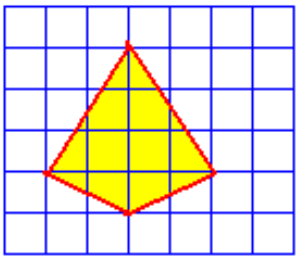

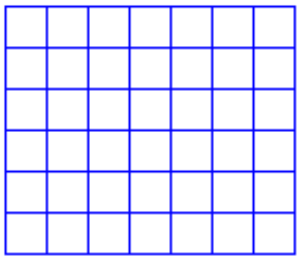

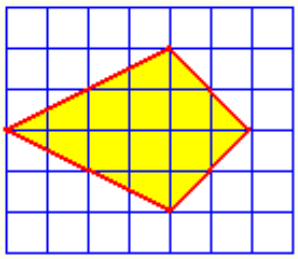

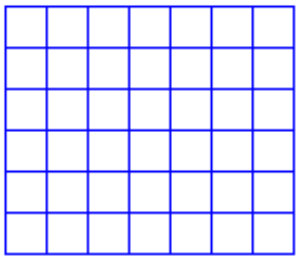

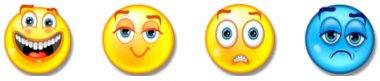

Entraînement 2 Reproduis les figures sur le quadrillage de droite et compte le nombre de carreaux